WORKSHEETSEVA

Name:.....

પાસાની રમત સાથે સરવાળો

ચિત્ર ગણો અને સાચી સંખ્યા સામે 0 કરો. અને સાચી પાસા ની સંખ્યા લખો. ઉદાહરણ પ્રમાણે.

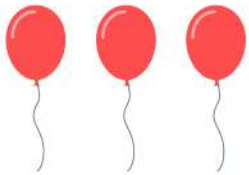	3 2 4	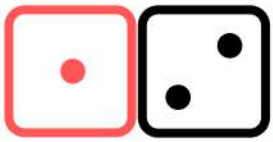	3 2 1
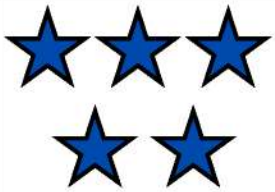	5 3 4	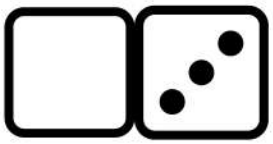	5 3 2
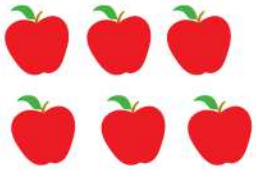	5 2 6	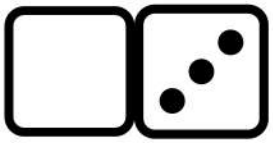	5 3 6
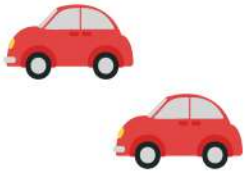	5 2 7	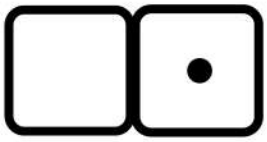	5 1 7
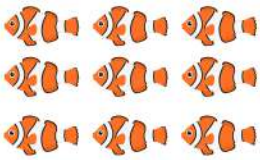	3 6 9	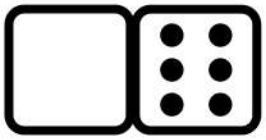	3 6 9
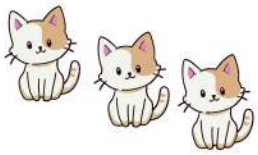	3 5 2	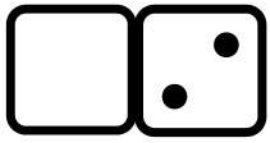	3 5 1
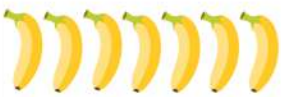	7 3 9	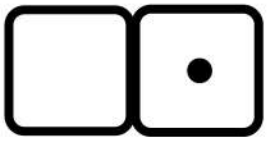	6 3 9

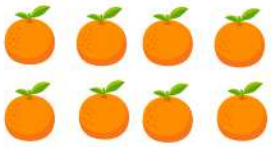	3 8 4	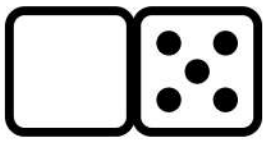	3 8 4
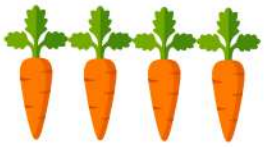	2 3 4	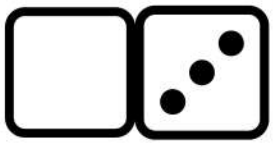	2 3 1
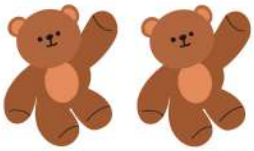	5 2 4	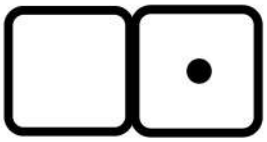	5 2 1
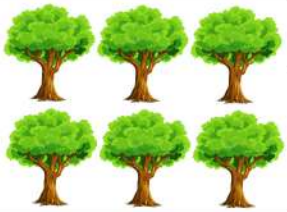	1 2 6	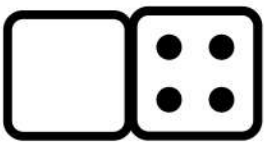	1 2 6
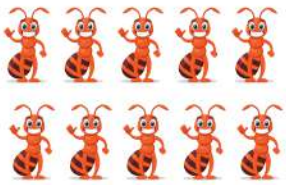	10 5 9	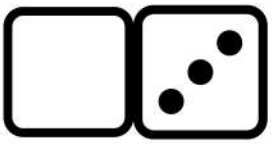	7 5 9
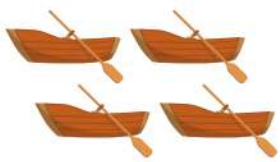	3 4 2	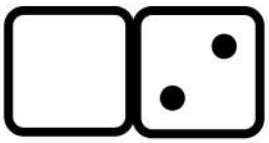	3 4 2
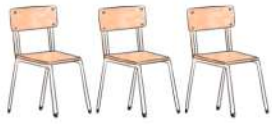	7 3 9	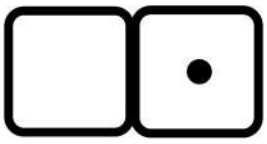	2 3 9

© www.WorksheetSeva.com