WORKSHEETSEVA

Name:.....

Data Handling

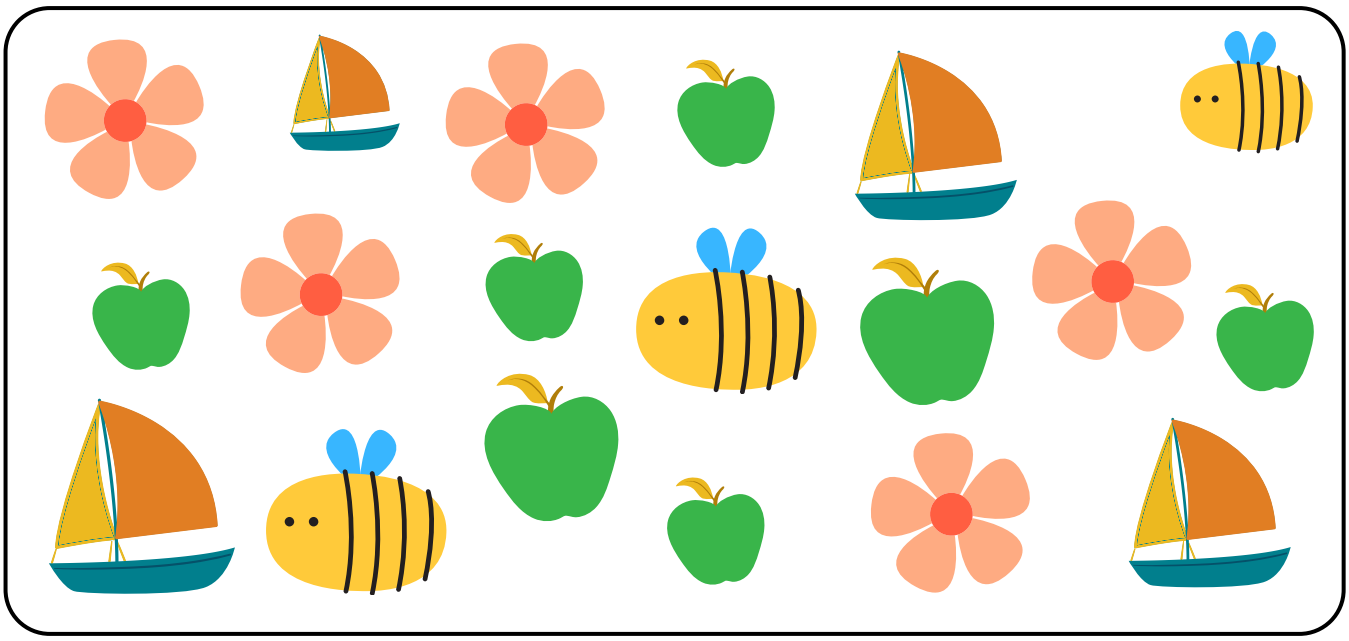

Count the number of each item, and complete the questions below:

1. Total number:				
2. Write in tally marks:				

3.

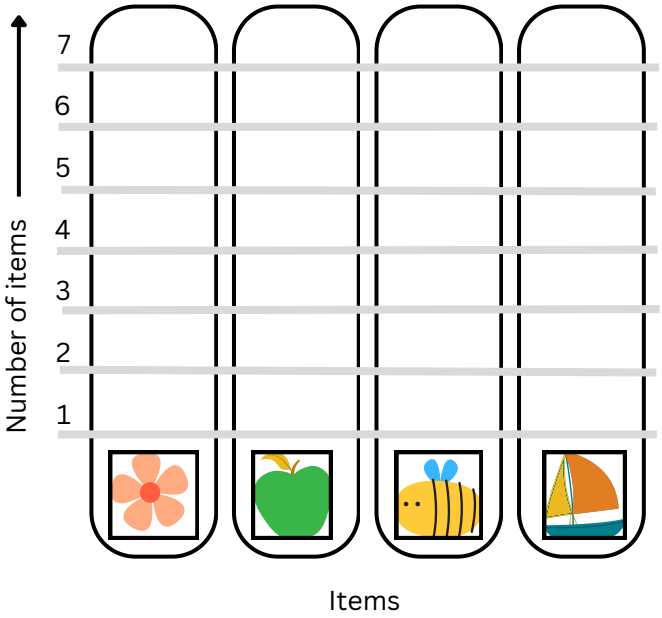

Complete the graph:

4. The most common item is:

5. The least common item is:

© www.WorksheetSeva.com

WORKSHEETSEVA

Name:.....

MY FAVORITE FRUIT

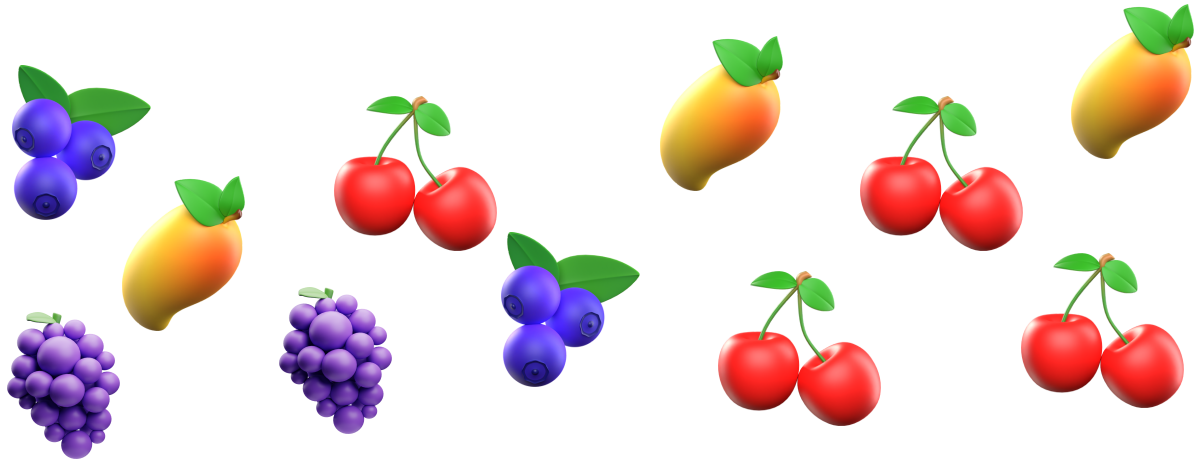

Mrs Brown asked her students what their favorite fruit was. Drag them into the table.

Cherries	Grapes	Mangos	Blueberries

1. What was the most popular fruit in the class?

_____

2. What was the least popular fruit in the class?

_____

3. How many people were surveyed in total?

_____

© www.WorksheetSeva.com

Name:.....

Data Handling

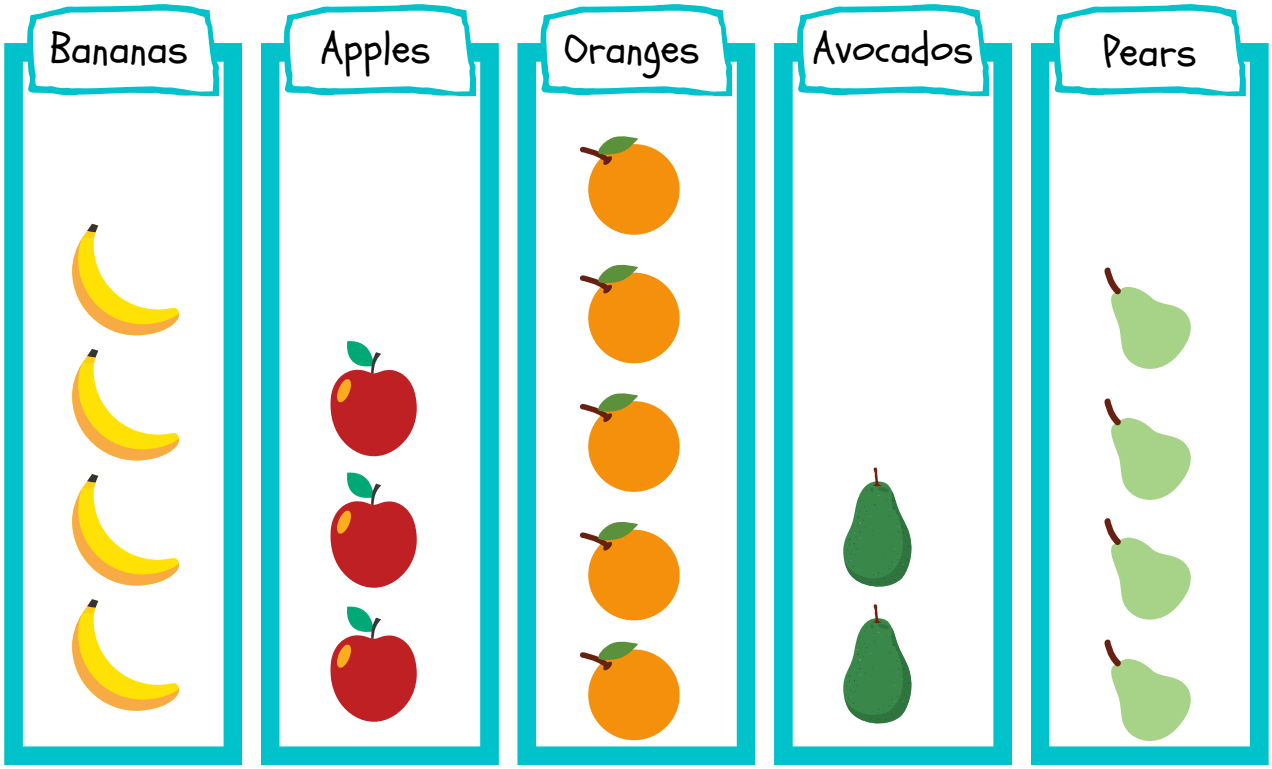

Answer the questions below based on the picture!

1. How many children like pear? _____
2. How many children like apple? _____
3. Which fruit do children like the most? _____
4. Which fruit do children like the least? _____
5. Which fruit do children like the same? _____

© www.WorksheetSeva.com

WORKSHEETSEVA

Name:.....

I spy with my little eye

SUMMER

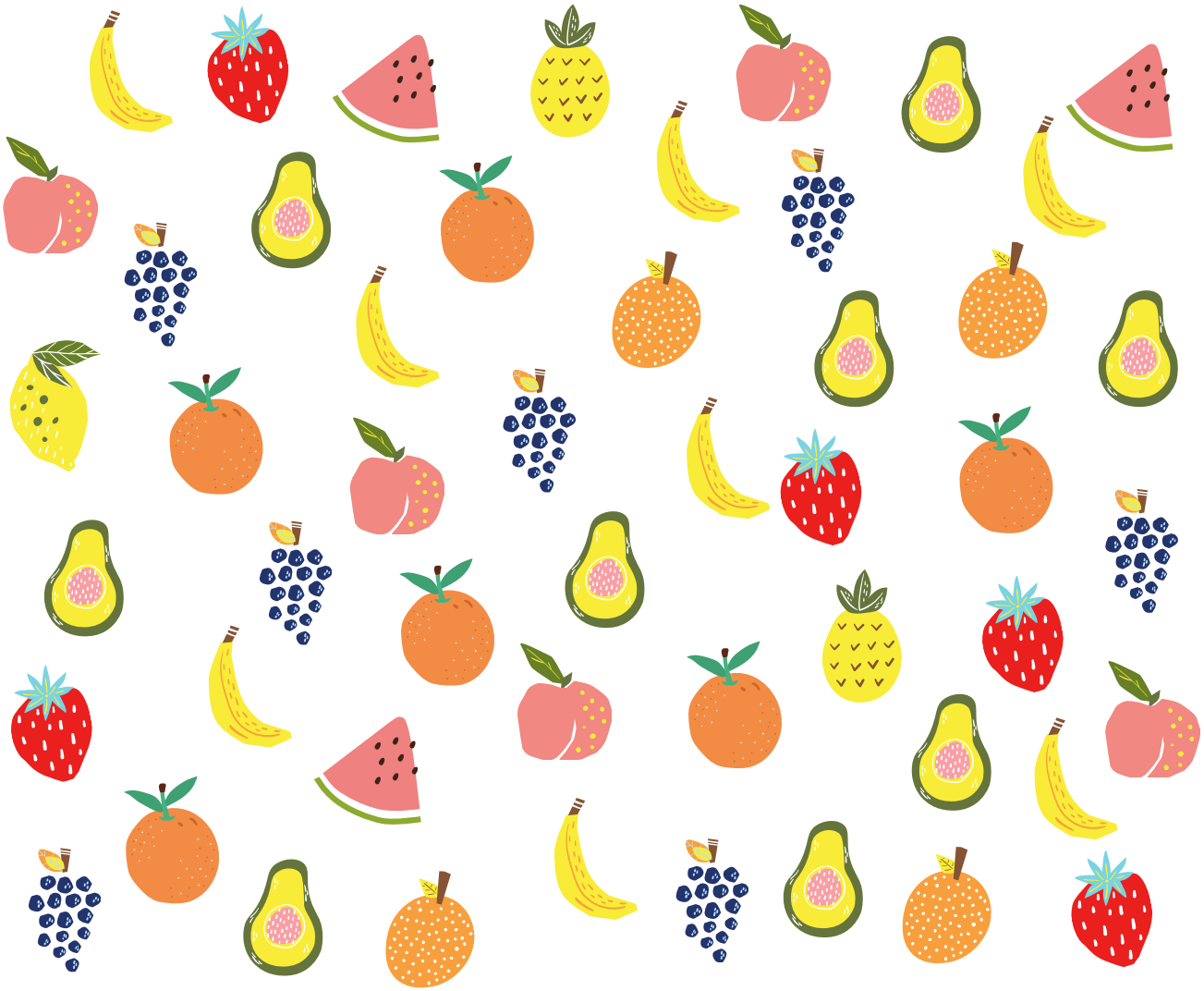

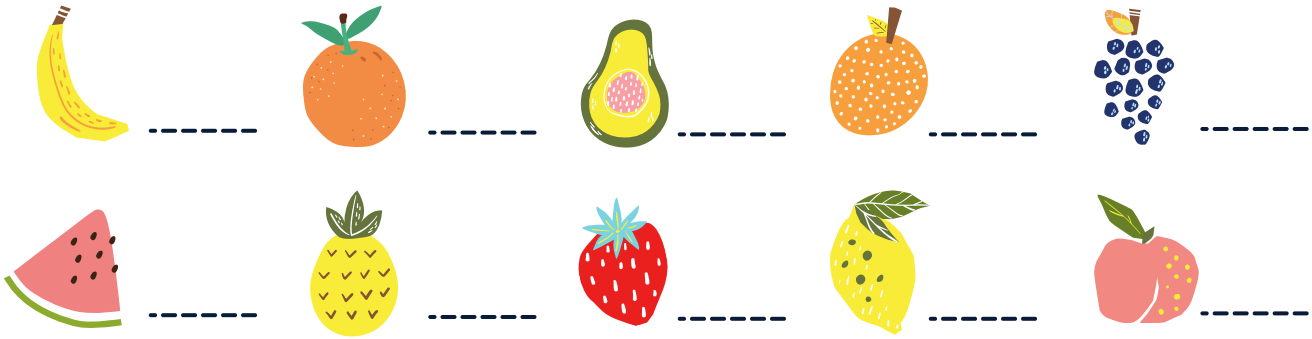

Count the pictures and write their numbers.

© www.WorksheetSeva.com