WORKSHEETSEVA

ADDITION WITHIN 5

Look at the pictures and fill in the boxes!

1. 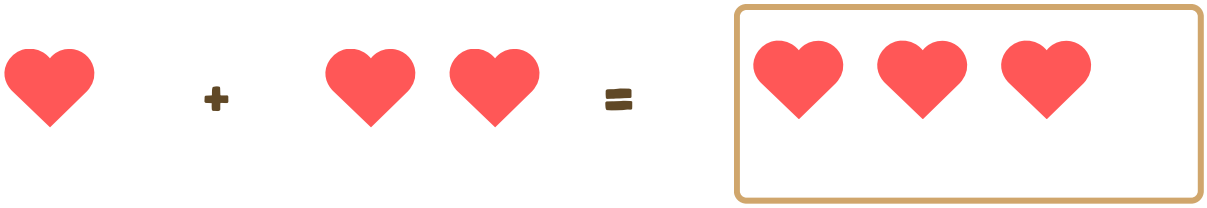

1 + 2 =

2. 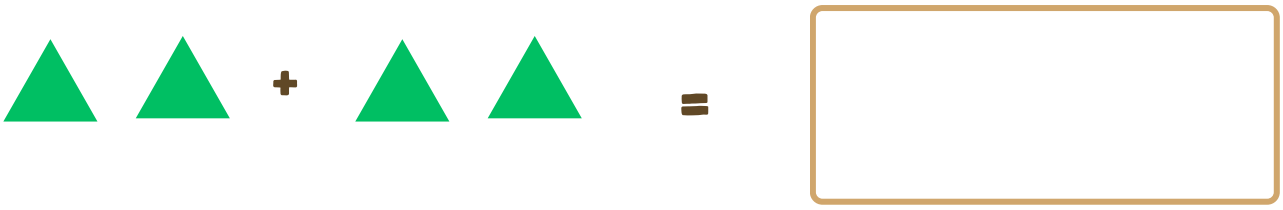

__ + __ =

3. 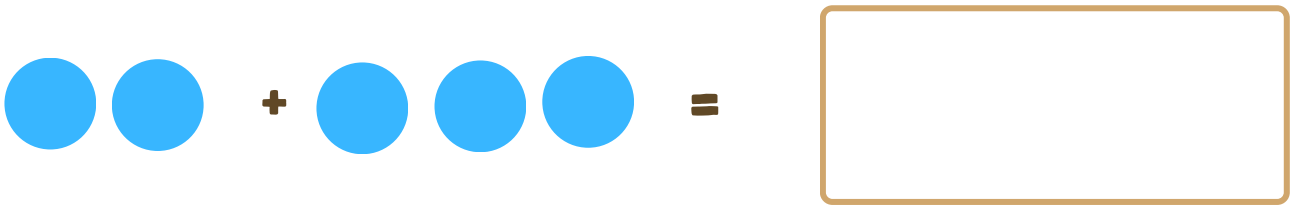

__ + __ =

4. 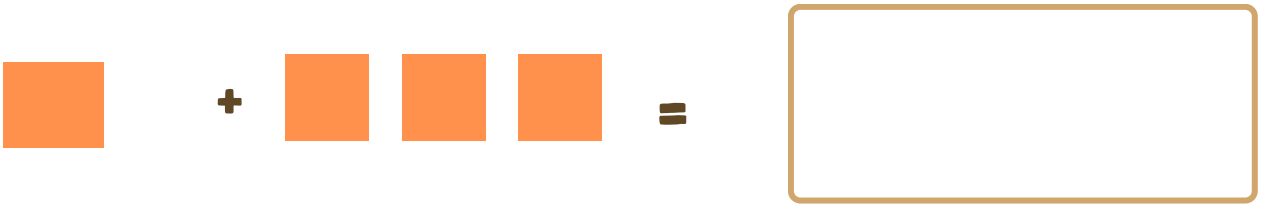

__ + __ =

© www.WorksheetSeva.com

WORKSHEETSEVA

SIMPLE ADDITION WITHIN 5

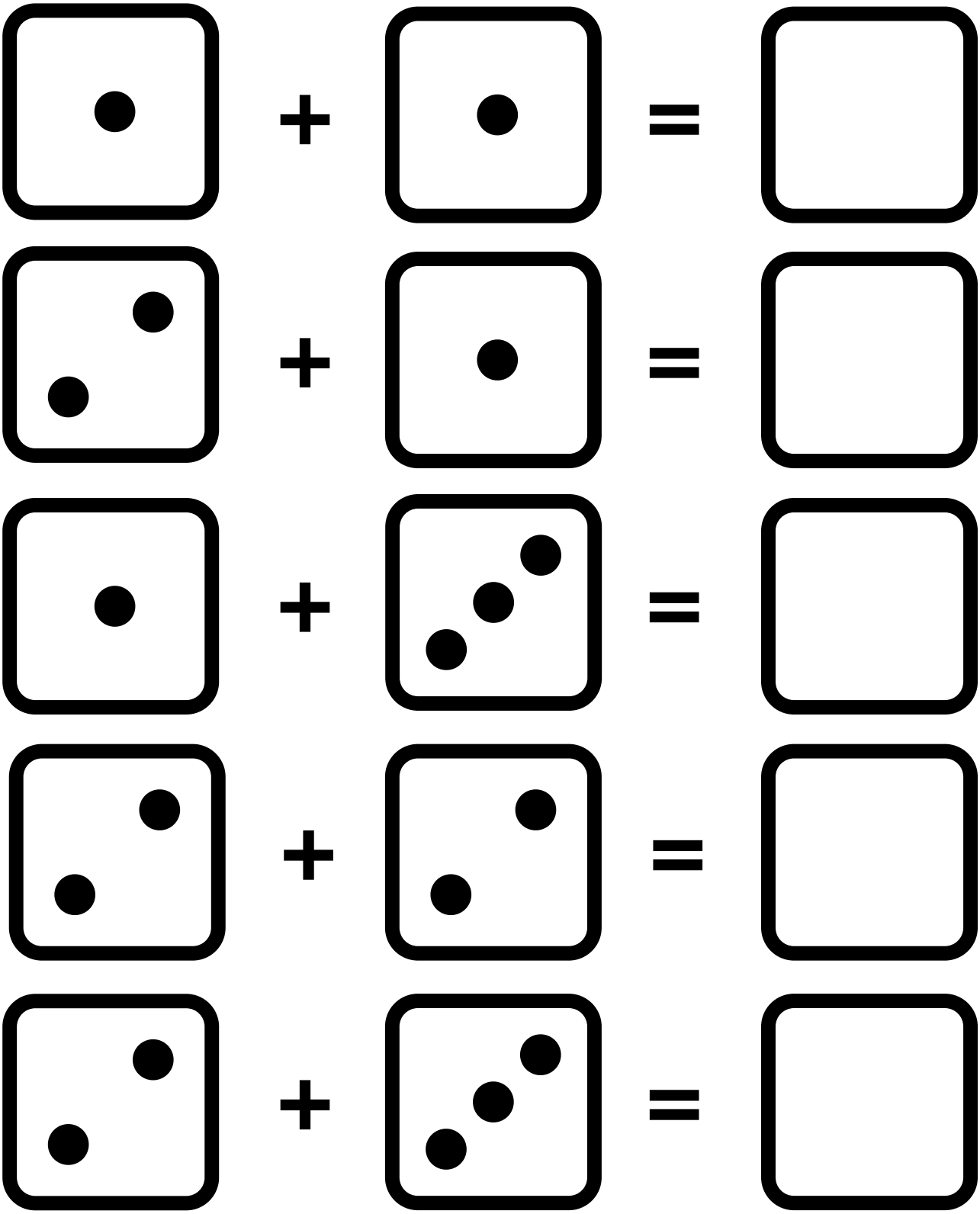

Add the numbers together to find the total.

© www.WorksheetSeva.com

WORKSHEETSEVA

Picture Addition

Let's count and add the shapes together! Write the number of shapes in the empty box on the right.

■	+	■ ■ ■	=	4
● ● ●	+	● ●	=	
▲ ▲	+	▲ ▲ ▲	=	
★ ★	+	★ ★	=	
♥ ♥ ♥ ♥	+	♥	=	
⬠ ⬠	+	⬠	=	
➡	+	➡	=	

© www.WorksheetSeva.com